Use these trees to figure out the equations.

(Draw or place jewels on the trees to help.)

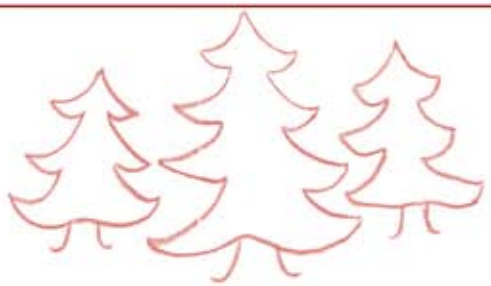 3x3=___	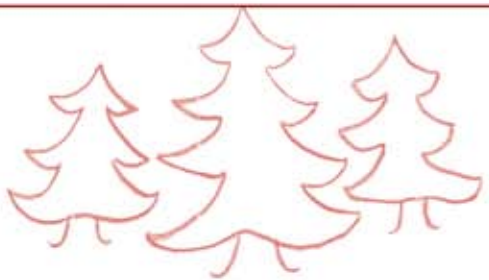 3x0=___
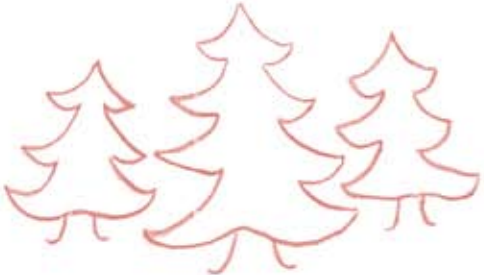 3x5=___	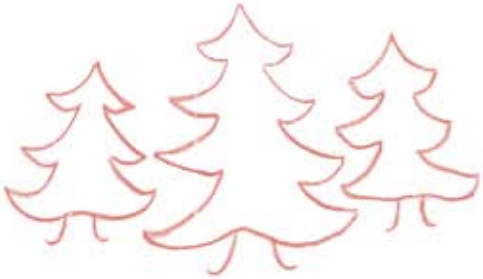 3x2=___

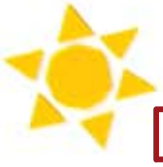

Draw four jewels on each tree..

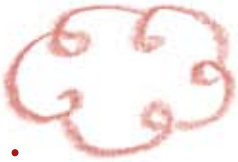

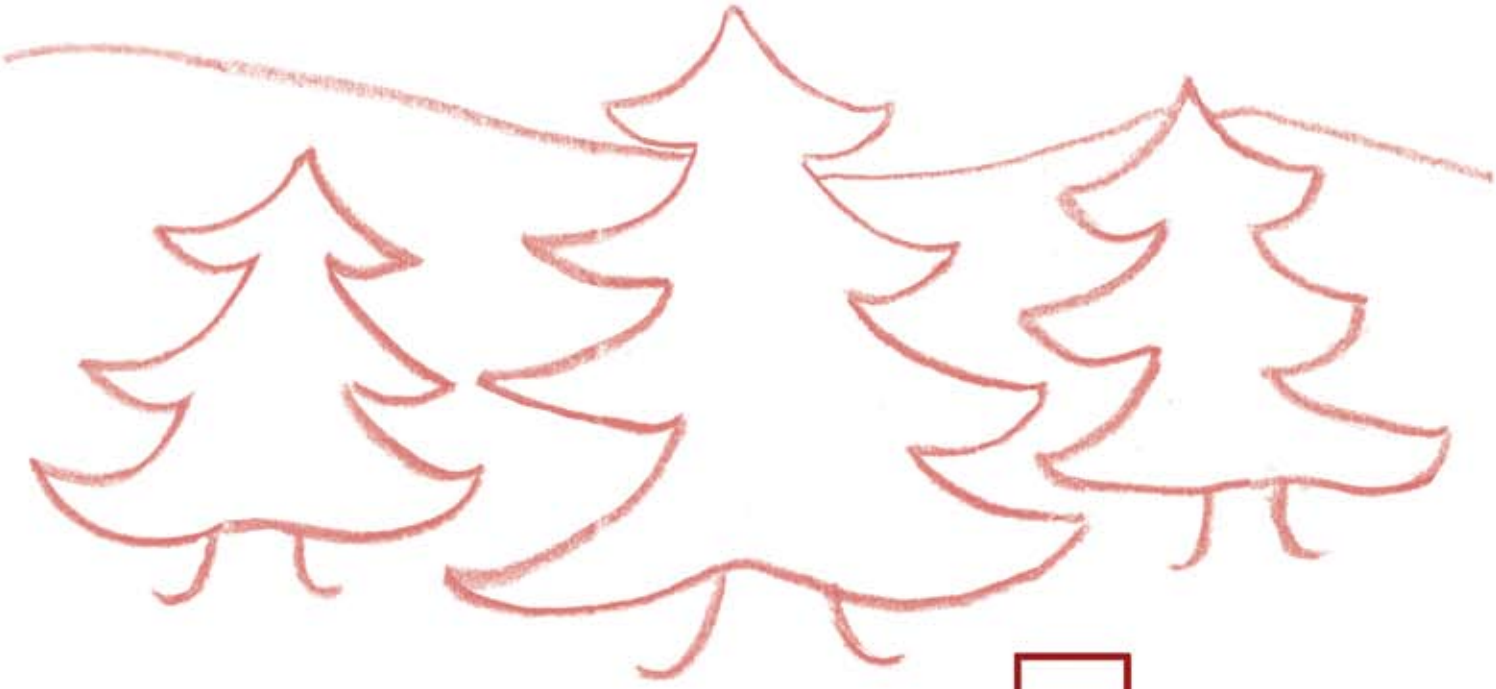

How much is 3x4? ☐

© arithmeticvillage.com